Trick or Cheesy?

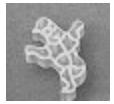

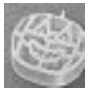

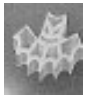

Sort the macaroni. Write how many in each circle.
Then color the graph & answer the questions!

10			
9			
8			
7			
6			
5			
4			
3			
2			
1			
	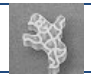	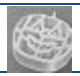	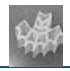

Circle what you have the most of. Put an X on what you have the least of.

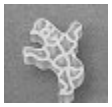
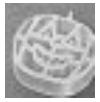
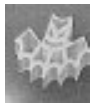

Which do you have more of? Circle your answer.

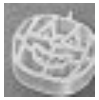
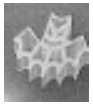

Which do you have more of? Circle your answer.

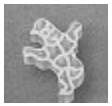
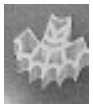

Sheet Copyright 2011 by C. Gallagher at www.teachingheart.net—Images Copyright Gone Country Graphics at http://www.gonecountrygraphics.com/